Chapter 2: Counting Numbers Up to 10

i.

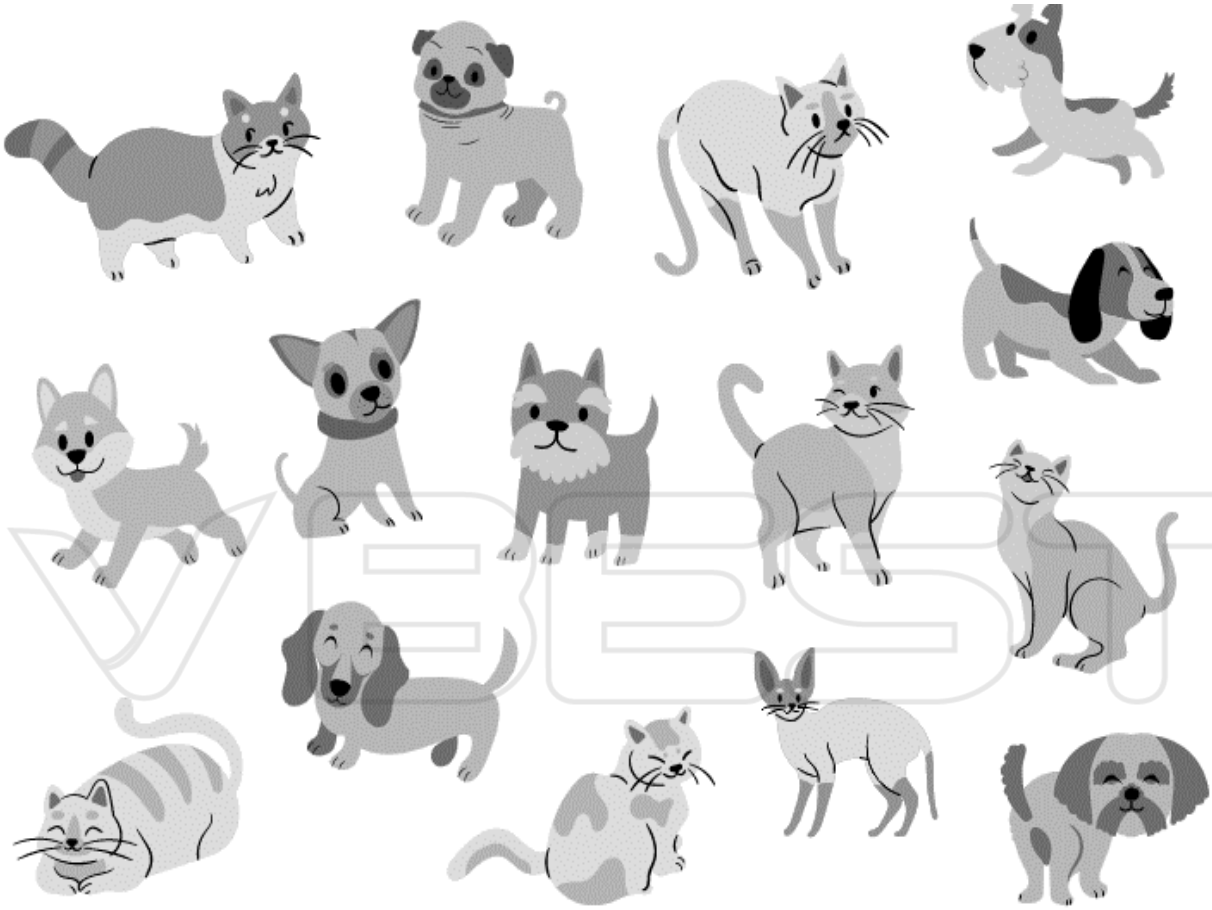

Count how many of each animal you see. Write the answers in the box provided below.

Cats ☐ Dogs ☐

ii.

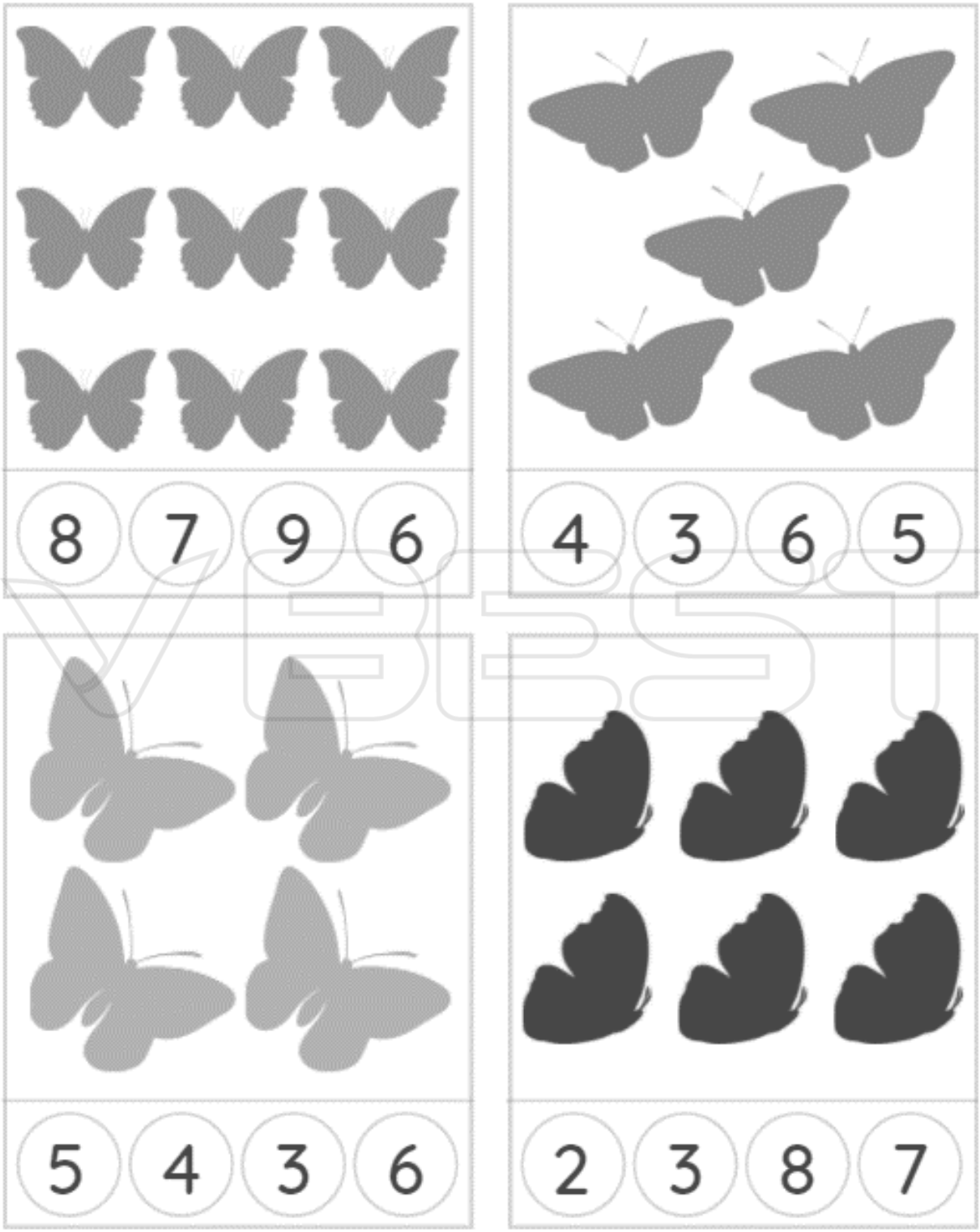

Count the number of butterflies in each box and colour the correct number.

iii. Count the animals in each box and colour the correct number.

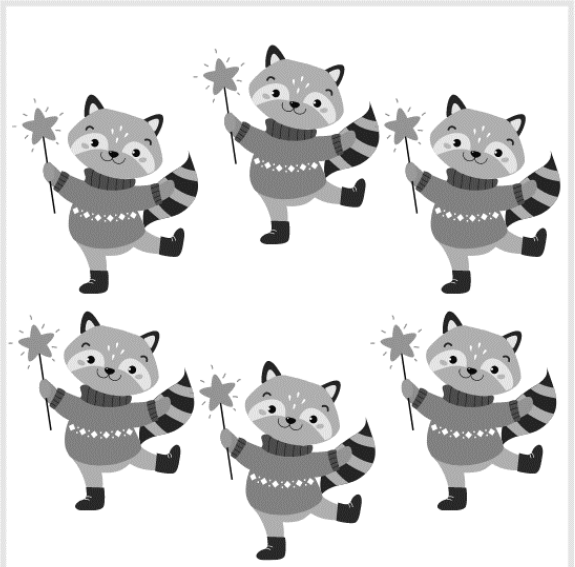

5 9 7 6

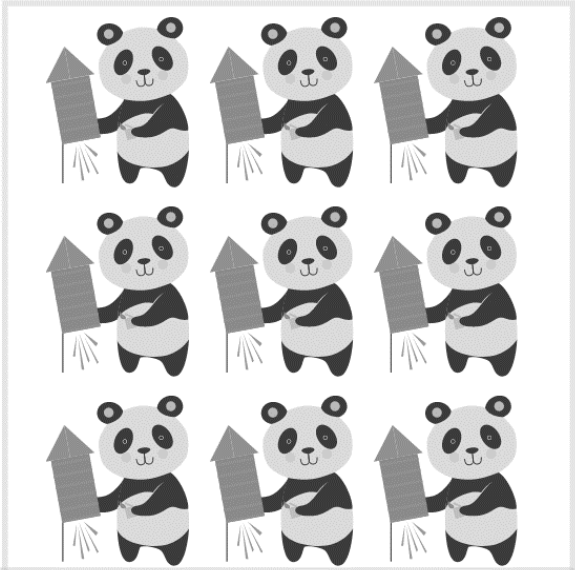

8 9 6 7

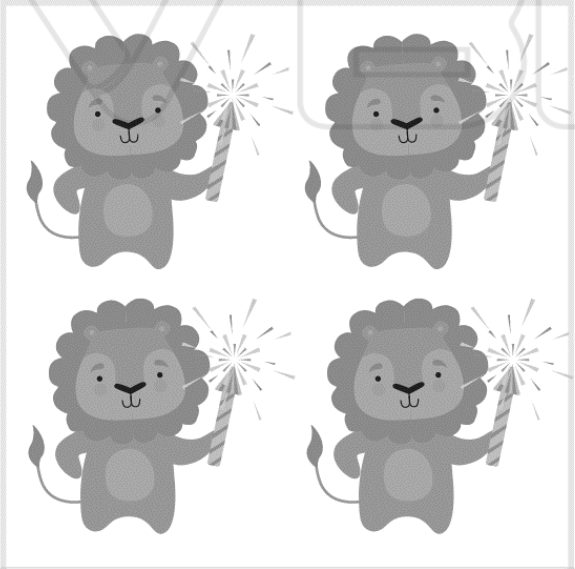

4 5 7 6

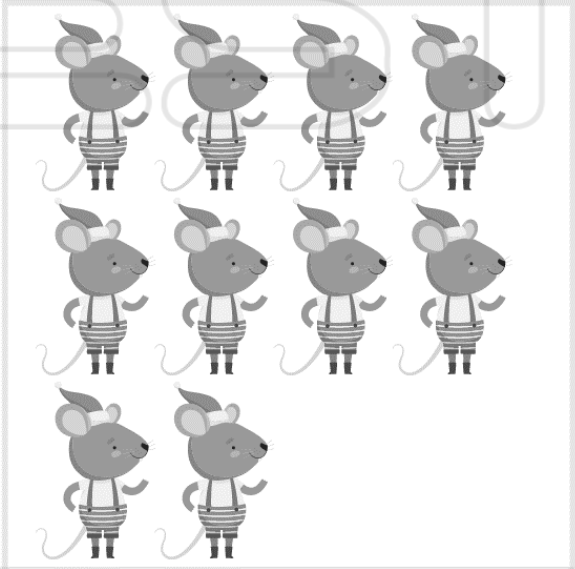

8 9 6 10

iv.

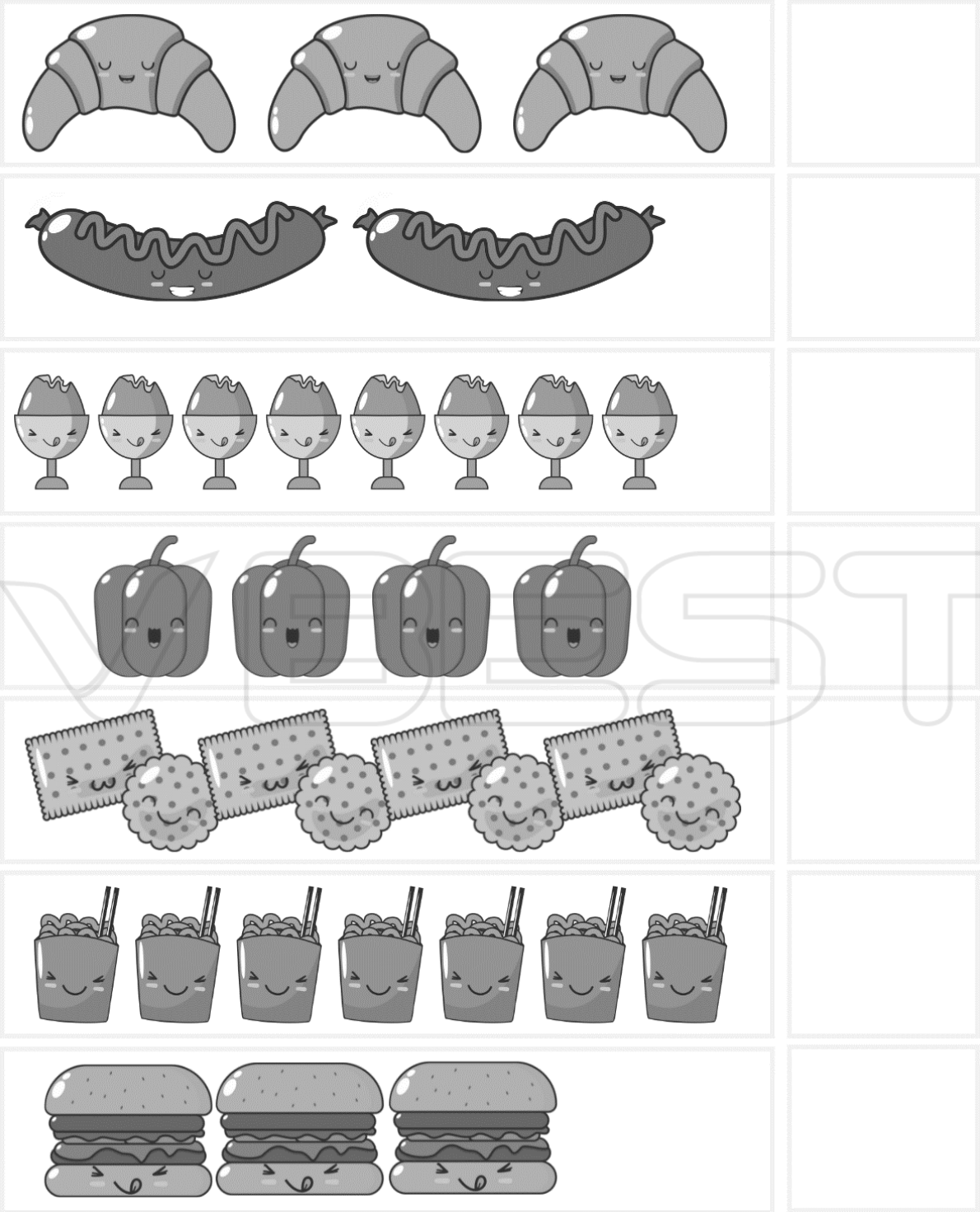

How many food elements do you count?
Write the number in the box next to it.

v.

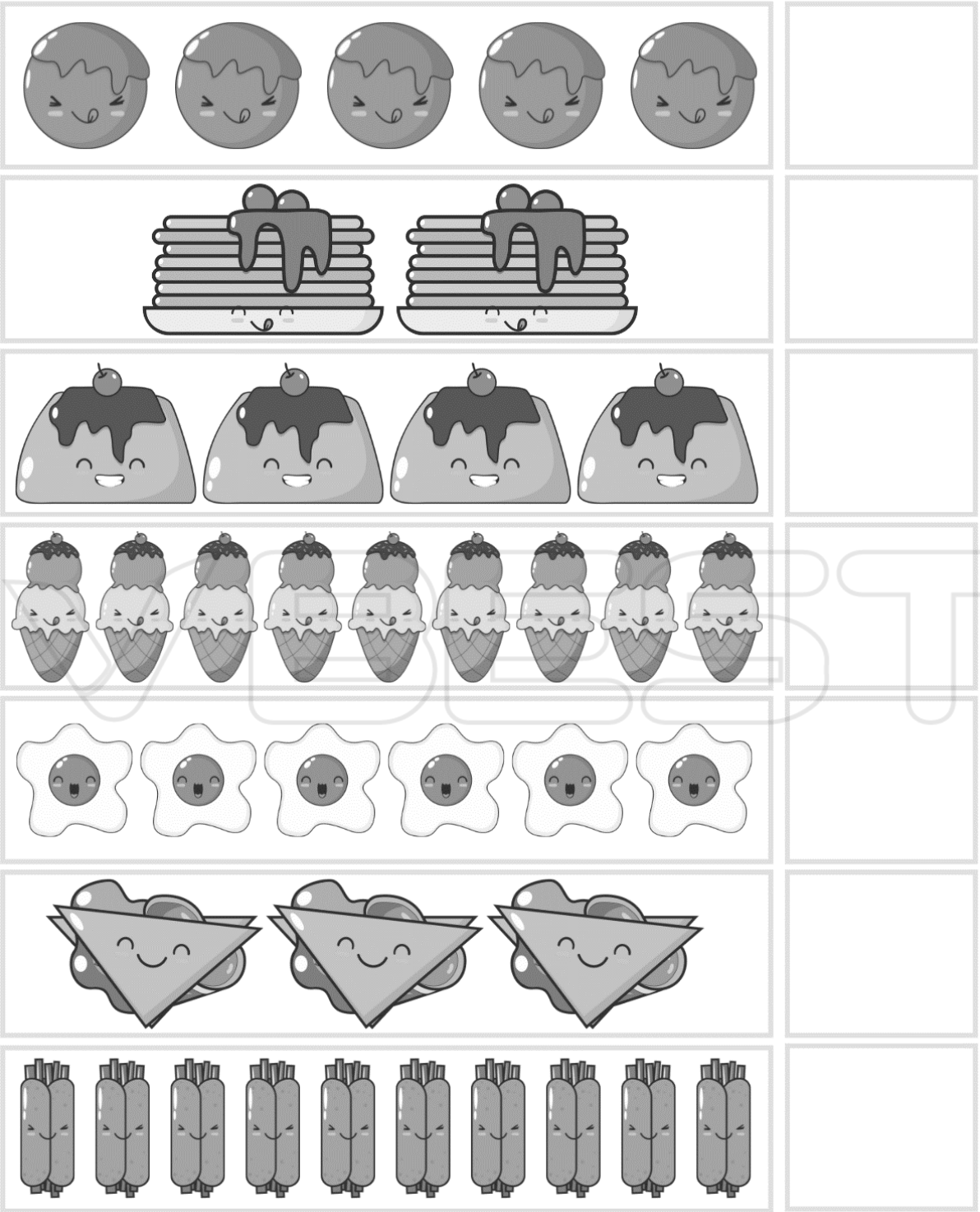

How many food elements do you count?
Write the number in the box next to it.

vi. Count and colour the exact number of cats.

3	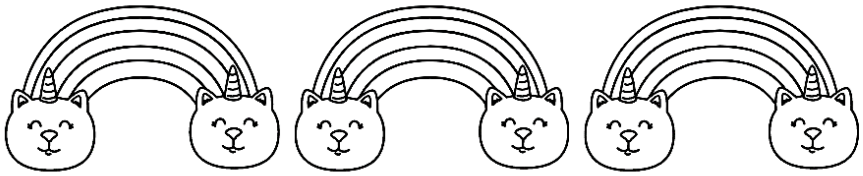
5	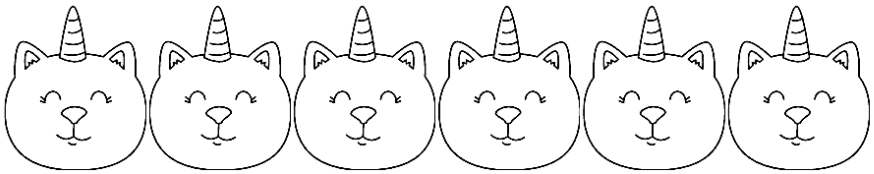
2	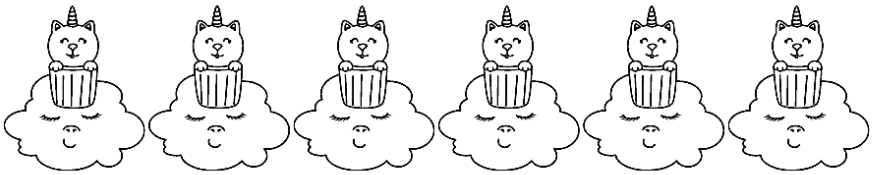
6	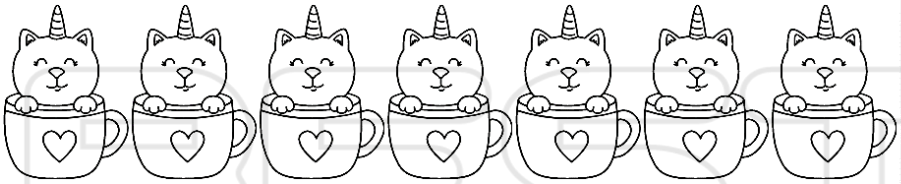
9	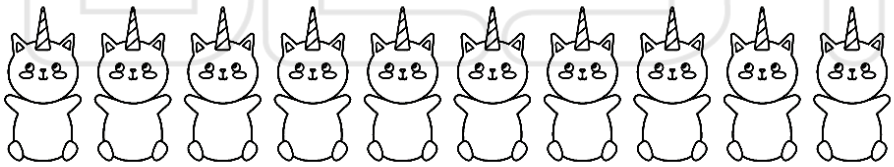
4	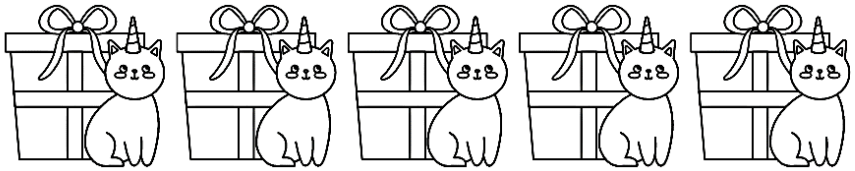
7	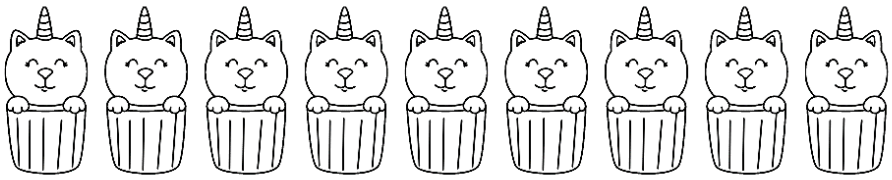

vii.

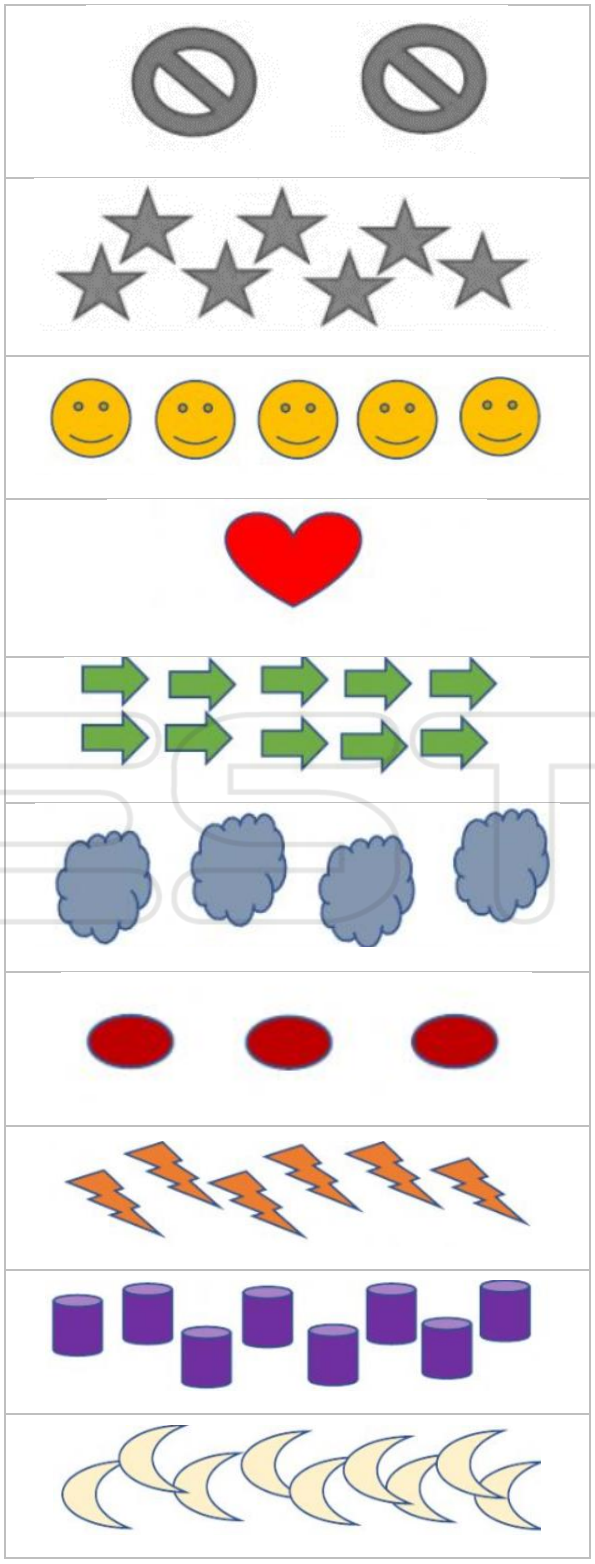

Make a match.

3
5
8
7
1
6
9
2
10
4

VBEST

viii. Write the numbers that come before and after the numbers in the middle.

7	8	9		2	
	7			6	
	4			9	
	3			10	
	5			1	

VBEST

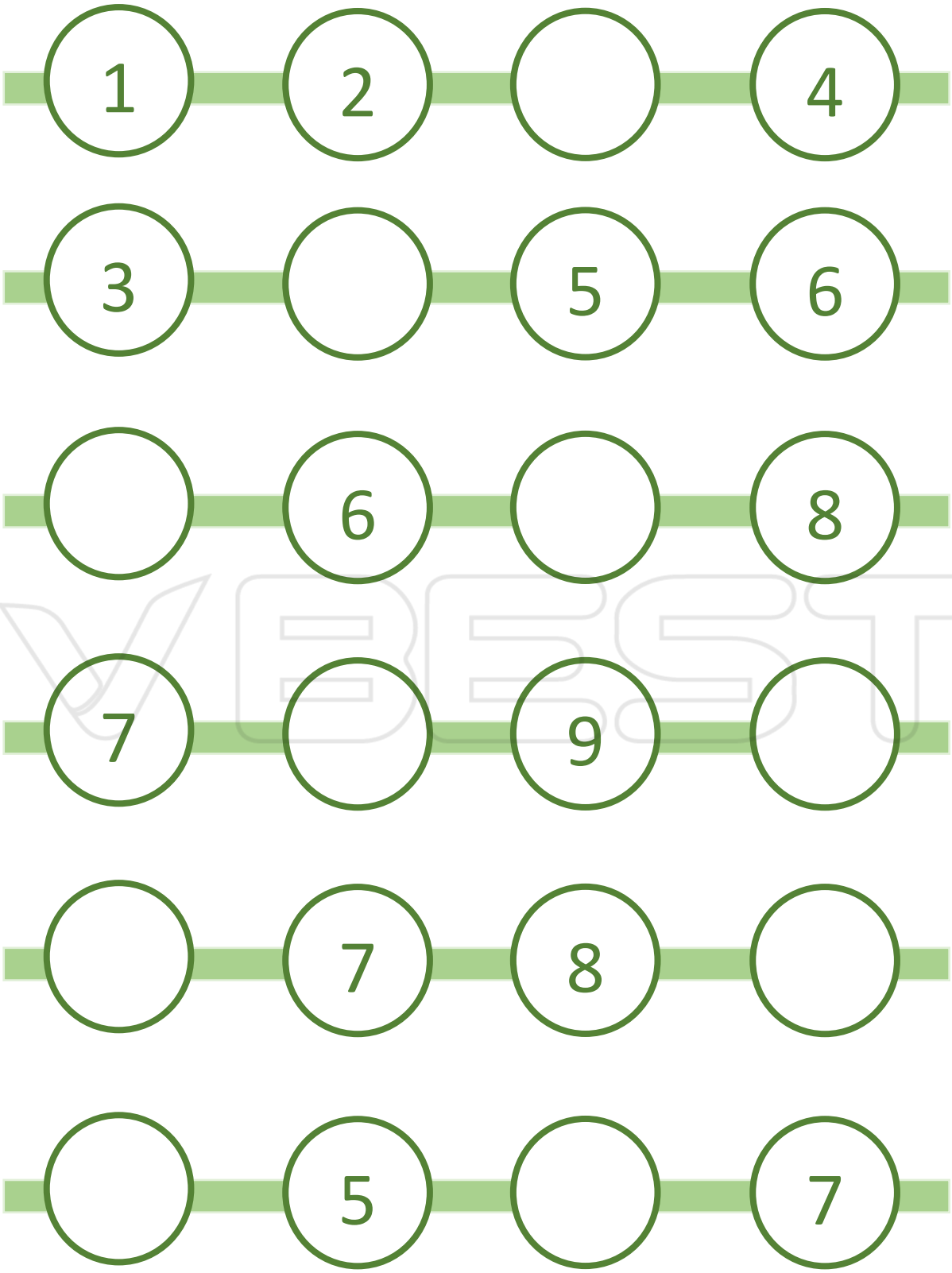

ix. Fill in the blanks.